Advanced Modeling Worksheet

NAME: _____ *Date:* _____ *Section:* _____

Directions

Make all the Metric parts below out of the proper materials and place the screen capture of the part and the I-properties box in the space below.

Screen Captures

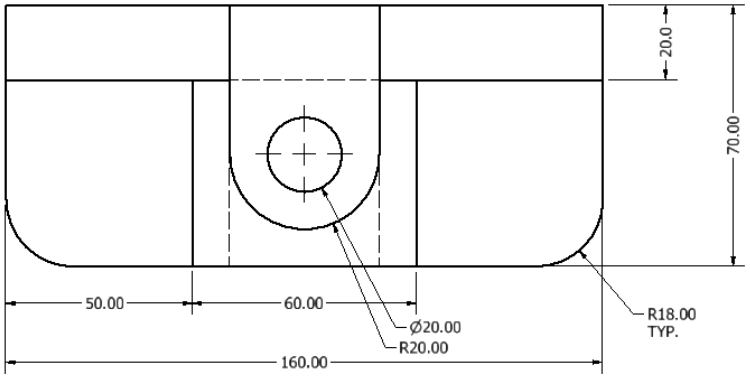

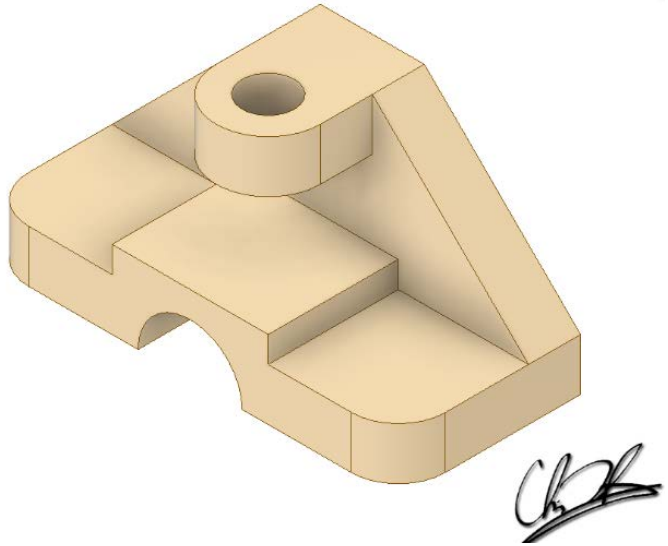

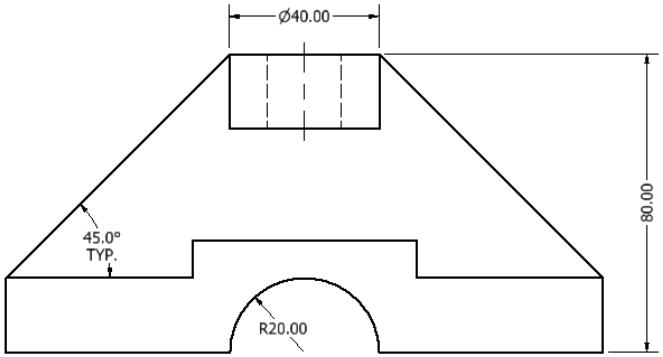

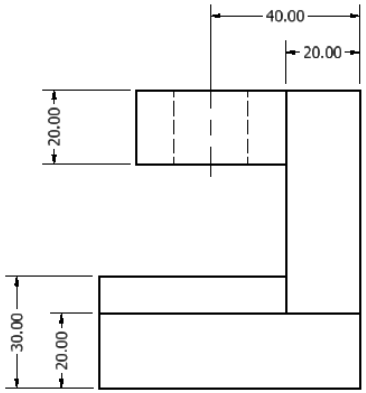

Model 1: Angle Block – Made of High-Density Polyethylene

NOTES:

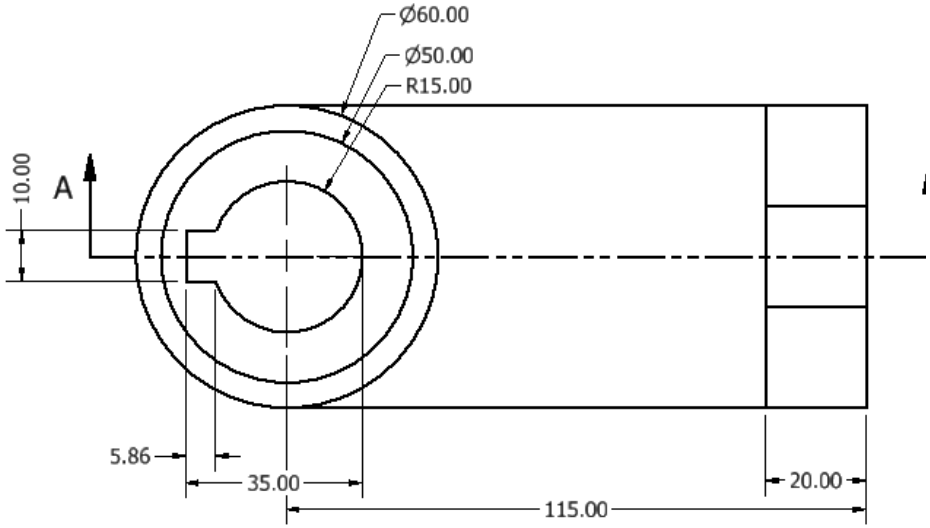

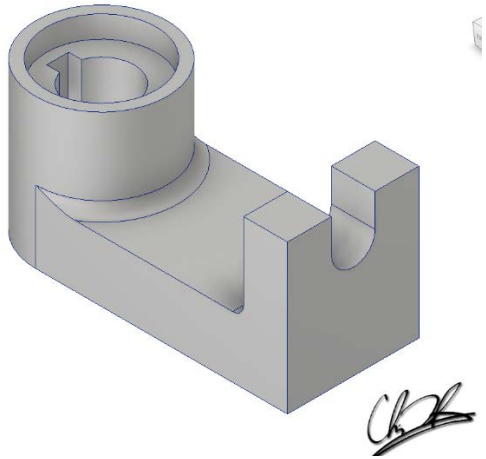

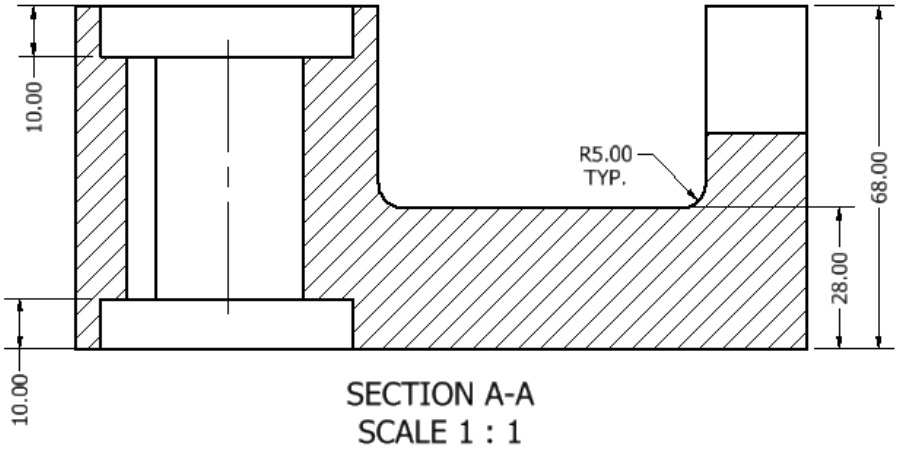

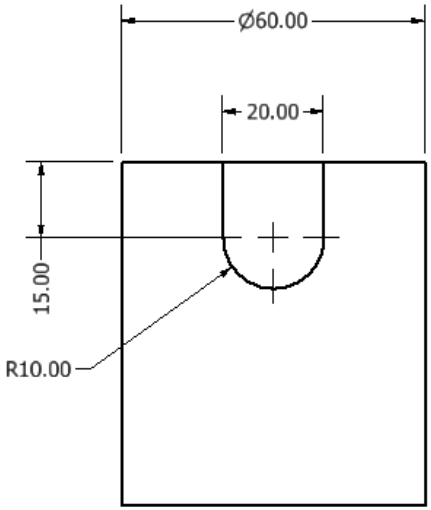

Model 2: Pole Bracket – Made of Aluminum 6061

NOTES:

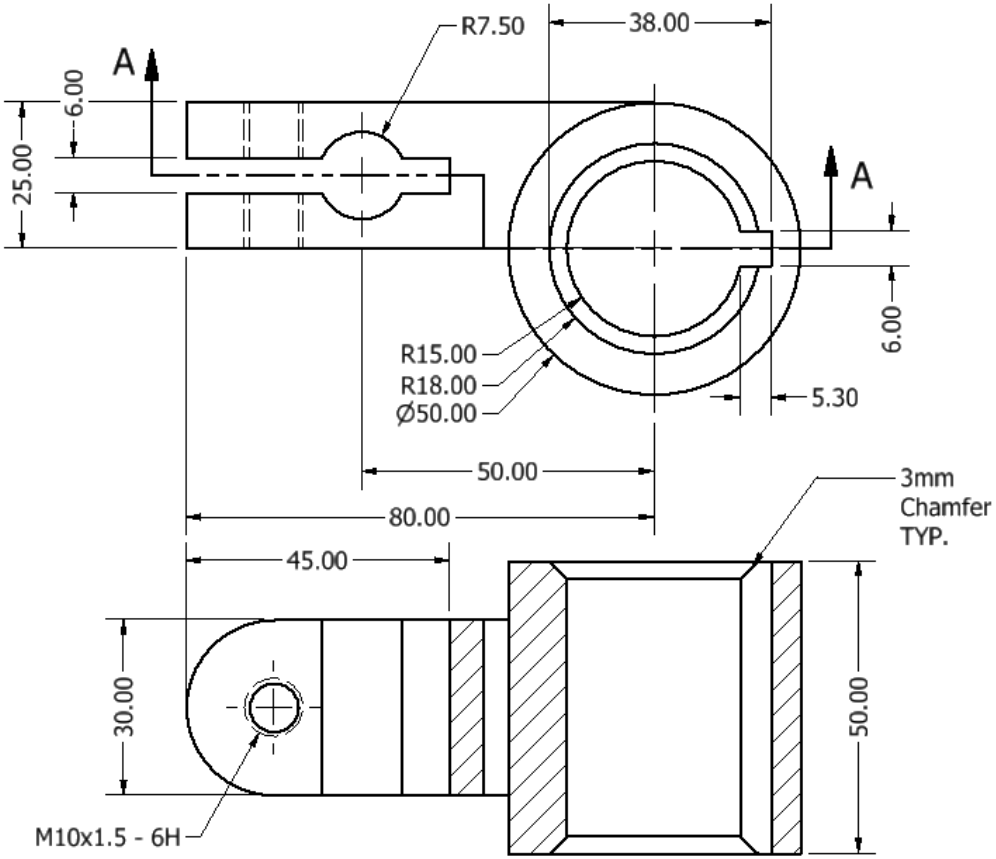

Model 3: Shaft Collar – Made of Cast Iron

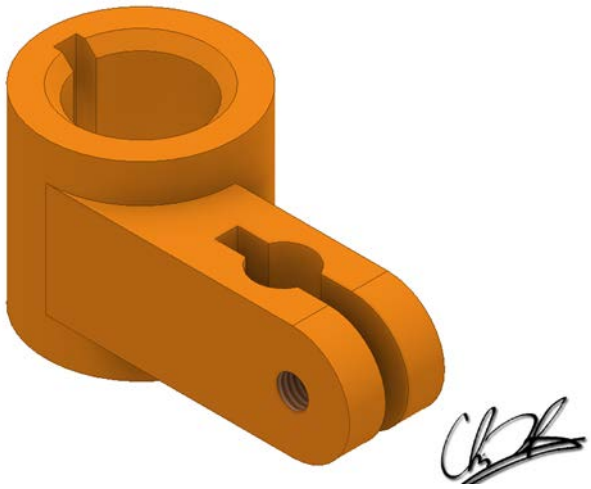

SECTION A-A
SCALE 1 : 1

NOTES:

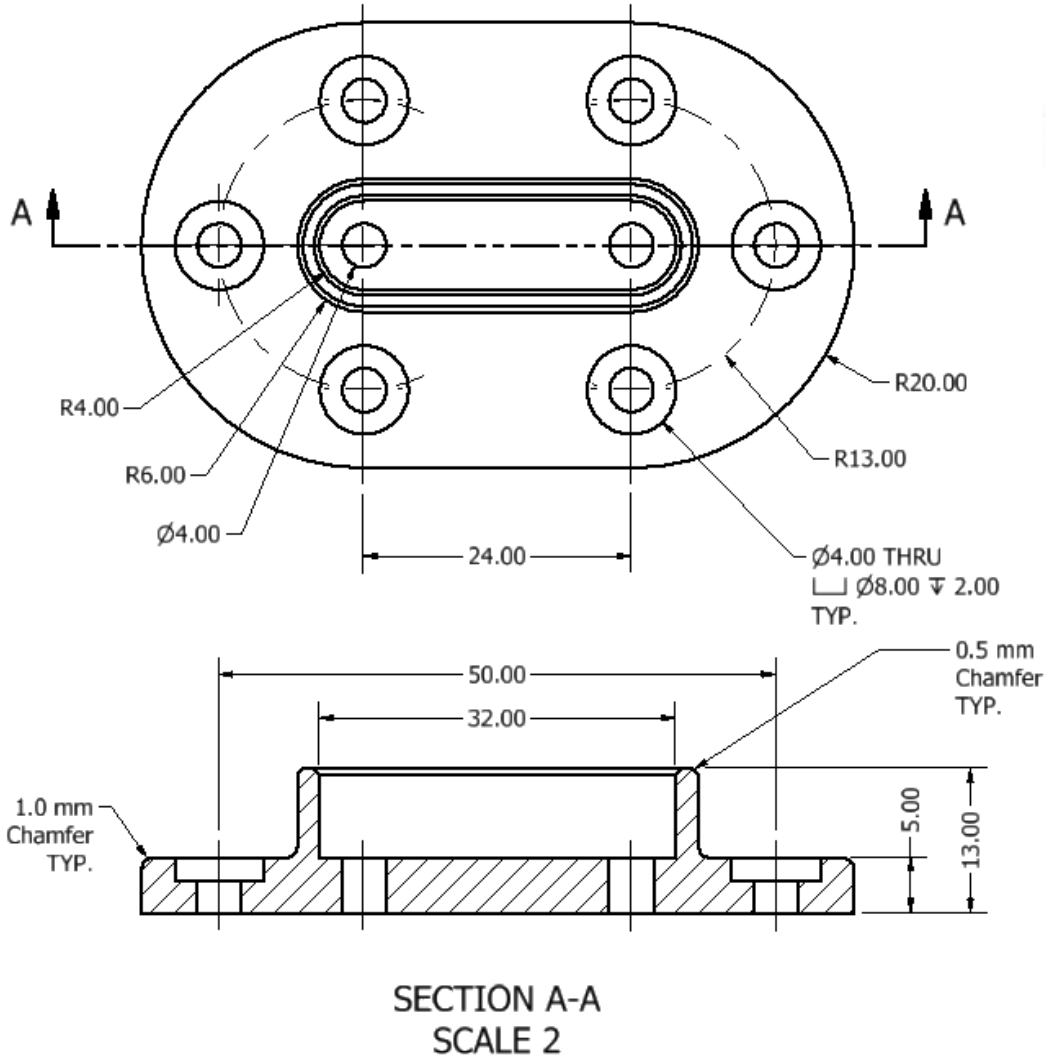

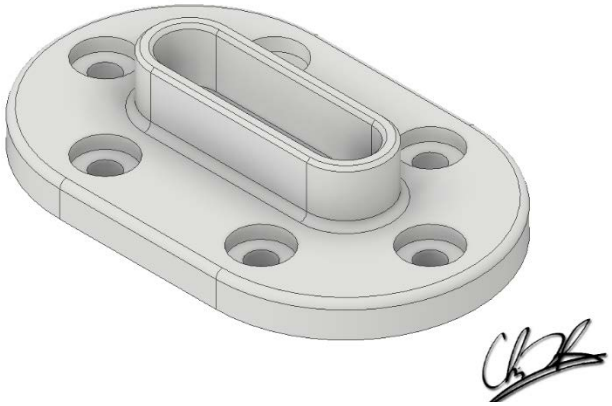

Model 4: Rail Flange – Made of ABS Plastic

NOTES:

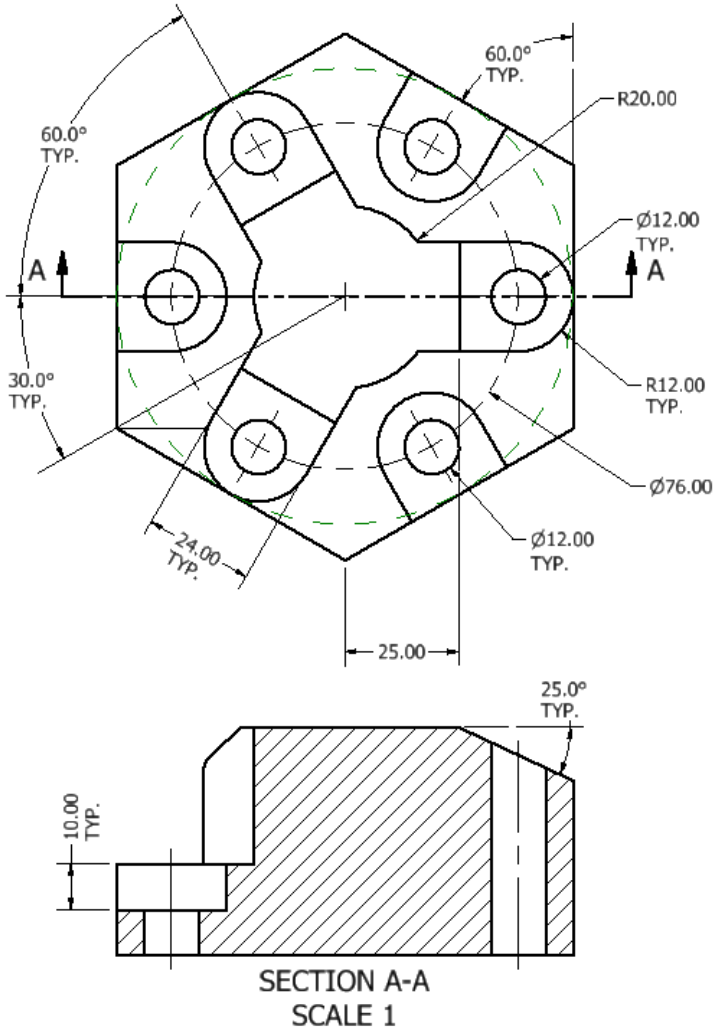

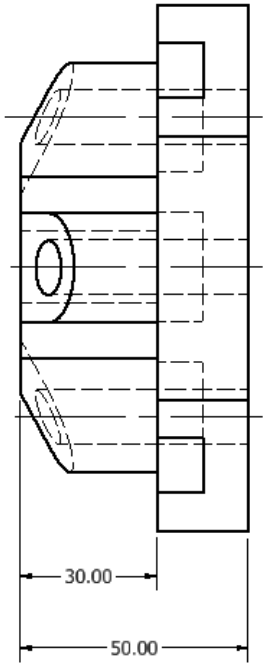

Model 5: Triple Beam Mount – Made of Brass

NOTES:

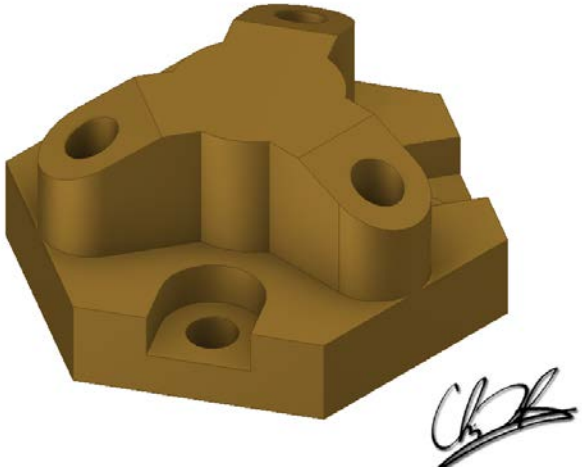

Dimension of the inscribed circle of the Hexagon = 100mm

CONCLUSION

1. What made these activities harder than the ones that you did before this?

2. Name 3 tools in your 3D modelling software that you got better at using because you did these activities. EXPLAIN briefly how these tools work.
   a. _____-

   b. _____-

   c. _____-

GOING BEYOND

Make a part that incorporates as many of the 3D modelling tools that you can think of.